policz liczbę oczek - w pustej kratce narysuj ile ich jest razem

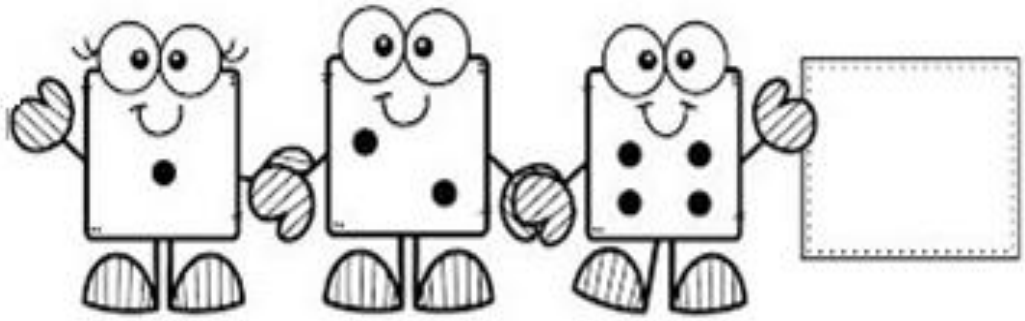

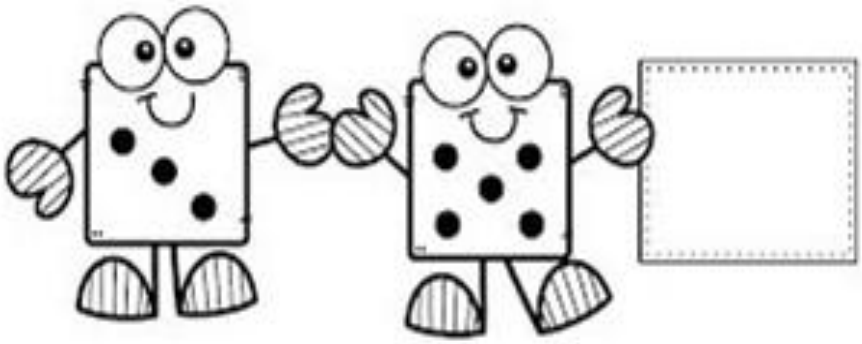

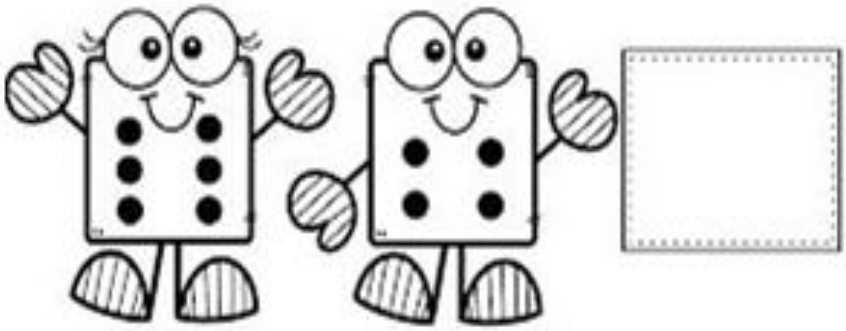

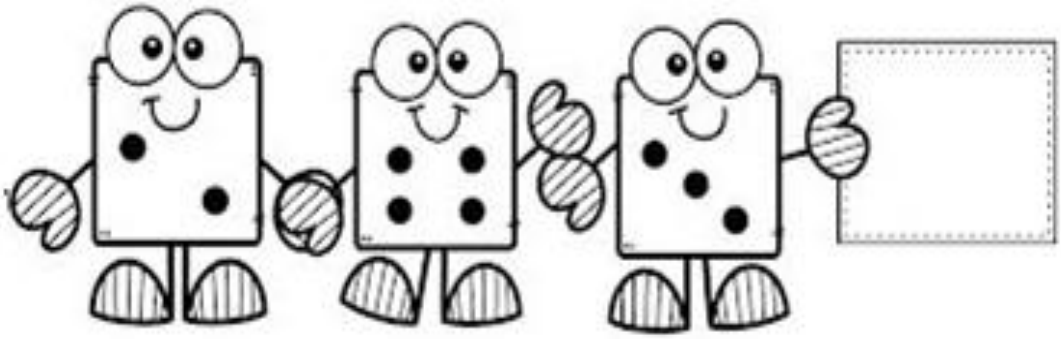

policz z sówkami-zapisz liczbę oczek cyframi i wykonaj dodawanie

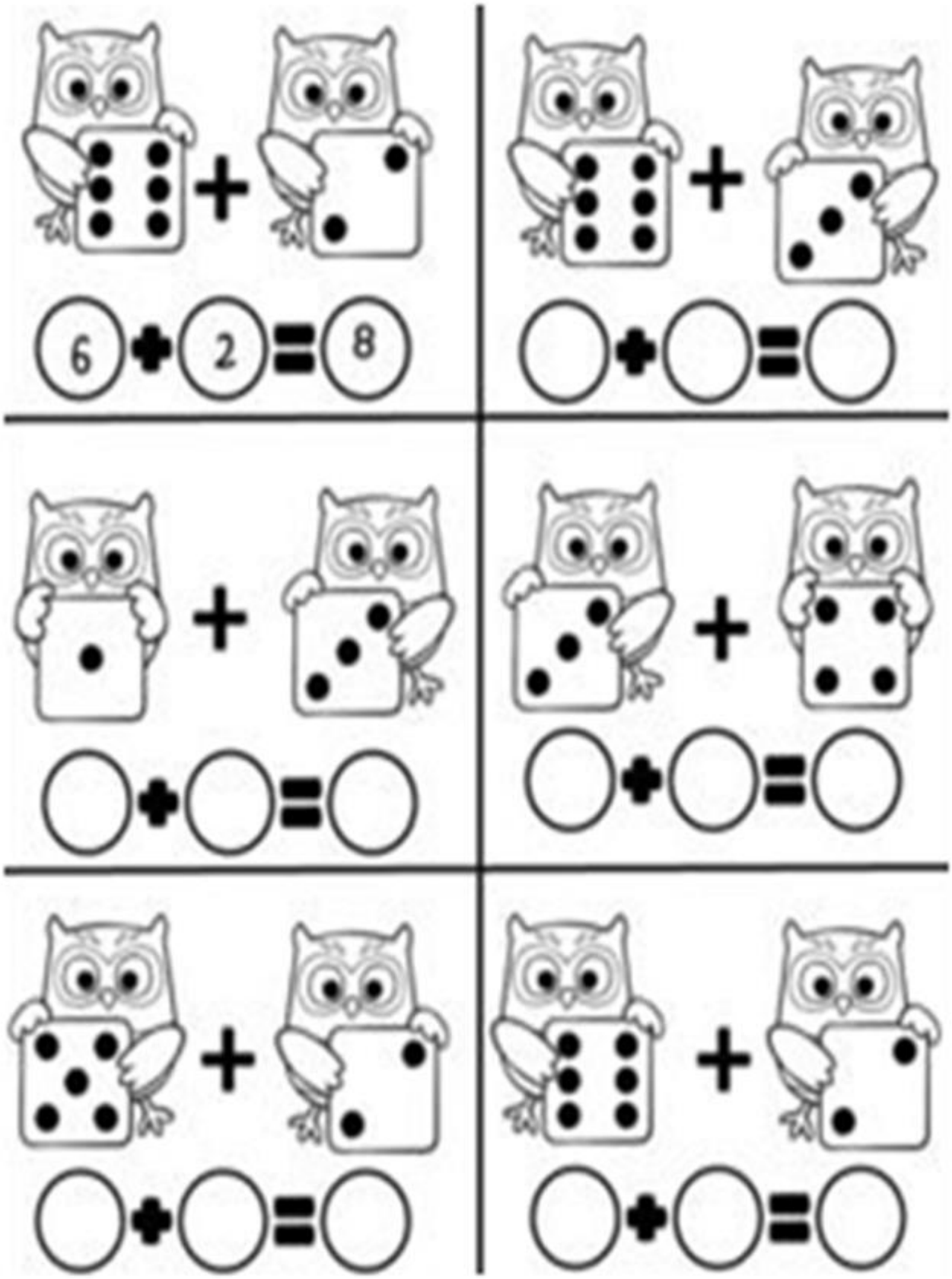

policz z biedronką- liczbę oczek zapisz cyframi i wykonaj dodawanie

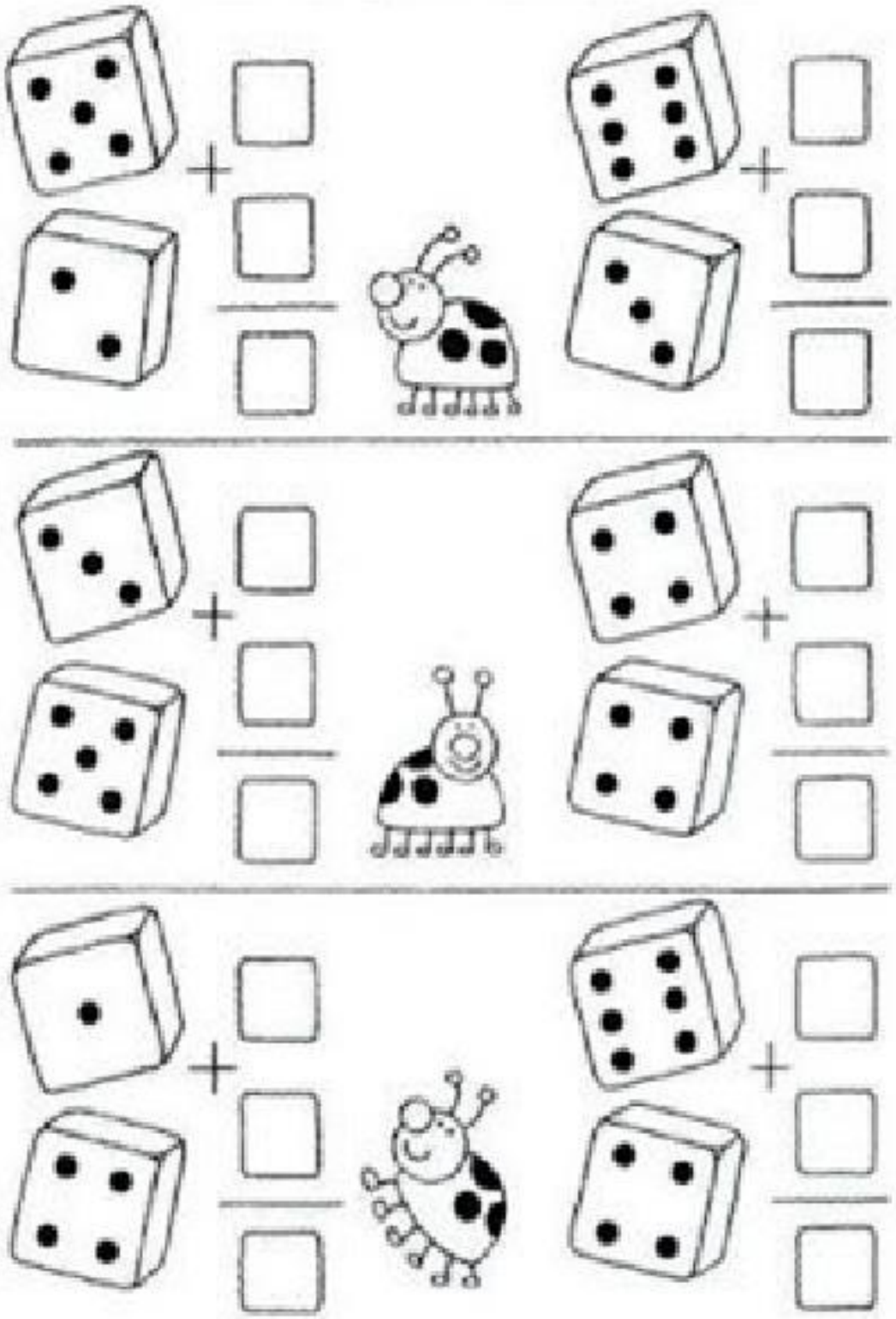

wykonaj działania - zacznij liczyć zgodnie z kierunkiem wskazanym przez strzałkę

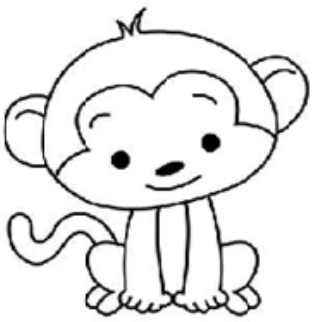

5				
+3		-4		+2
				-1
	+3		-4		+3
-1				
	+3			
	-2			

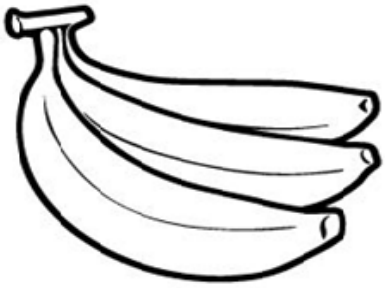

wykonaj działania - zacznij liczyć zgodnie z kierunkiem wskazanym przez strzałkę

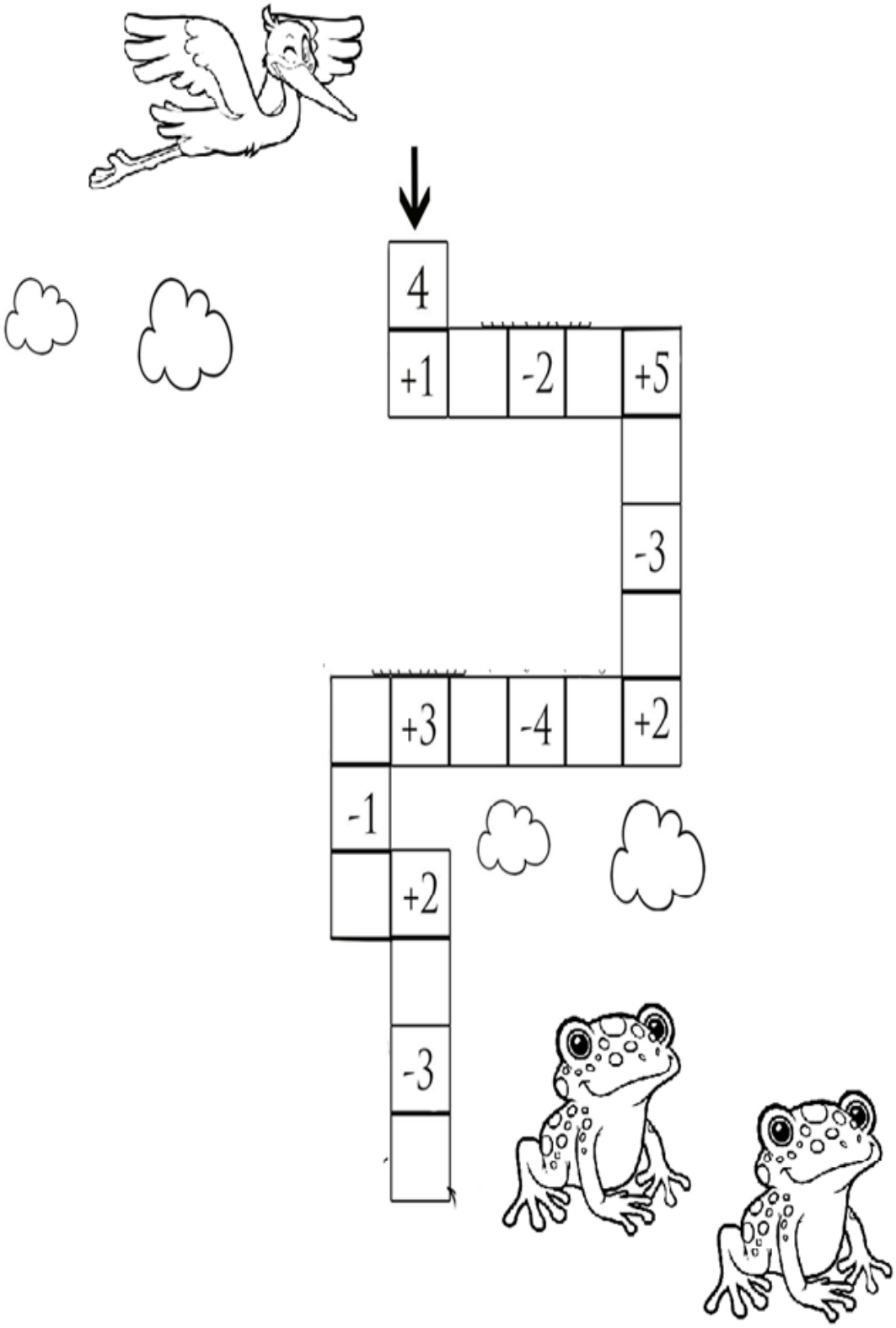

wykonaj działania - zacznij liczyć zgodnie z kierunkiem wskazanym przez strzałkę

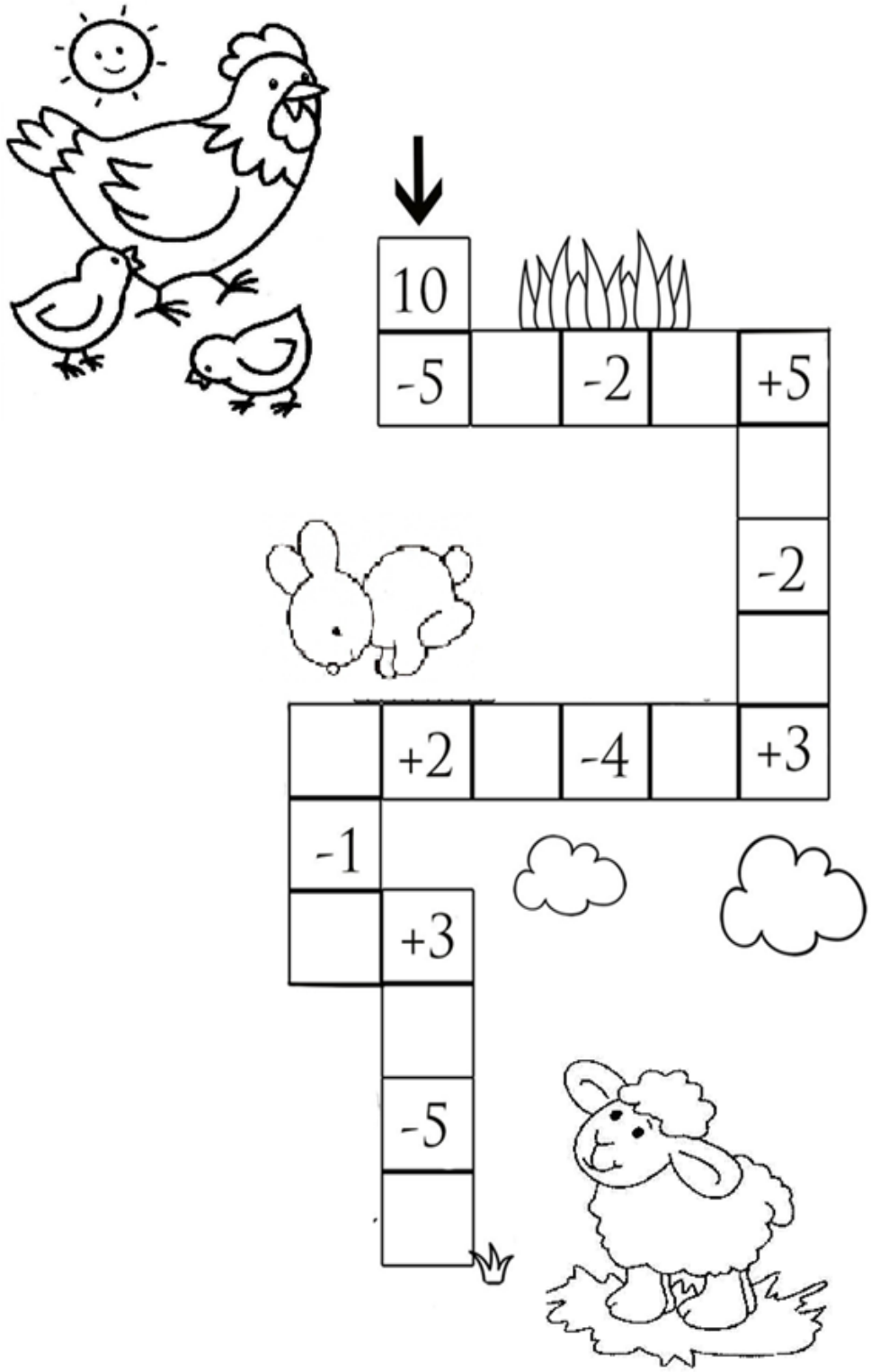